Name _____

COUNT AND MATCH

Count the pictures. Add and write the correct sum in the box.

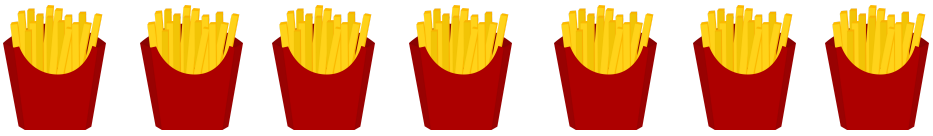

10

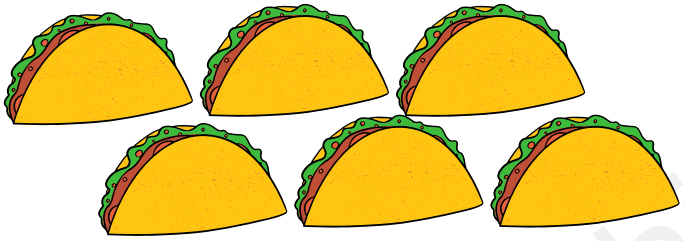

9

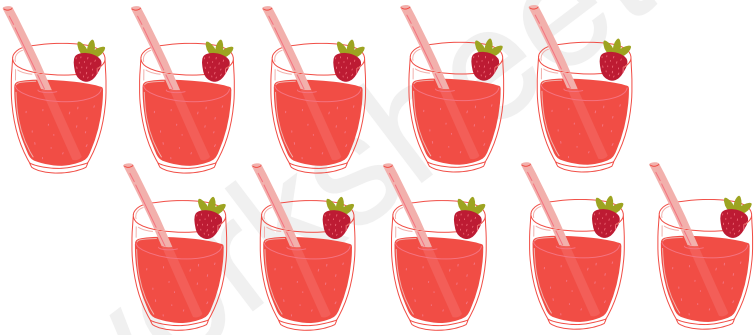

8

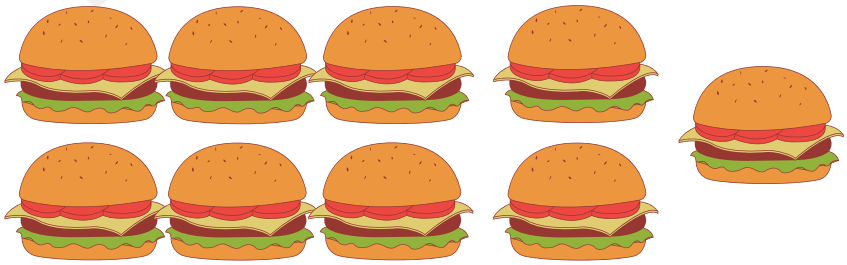

6

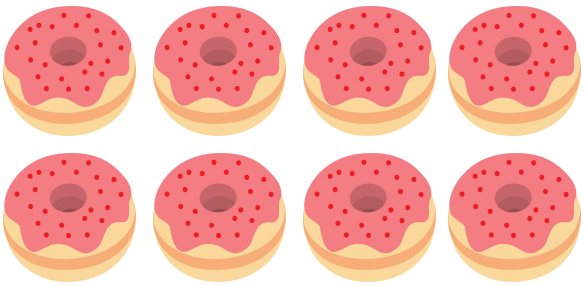

7

worksheethive.com