Name _____

Missing Numbers

Write the missing numbers from 51- 100.

	52					57			

			64						70

71					76				

		83						89	

				95					

worksheetho.com