Name _____

SUBTRACTION

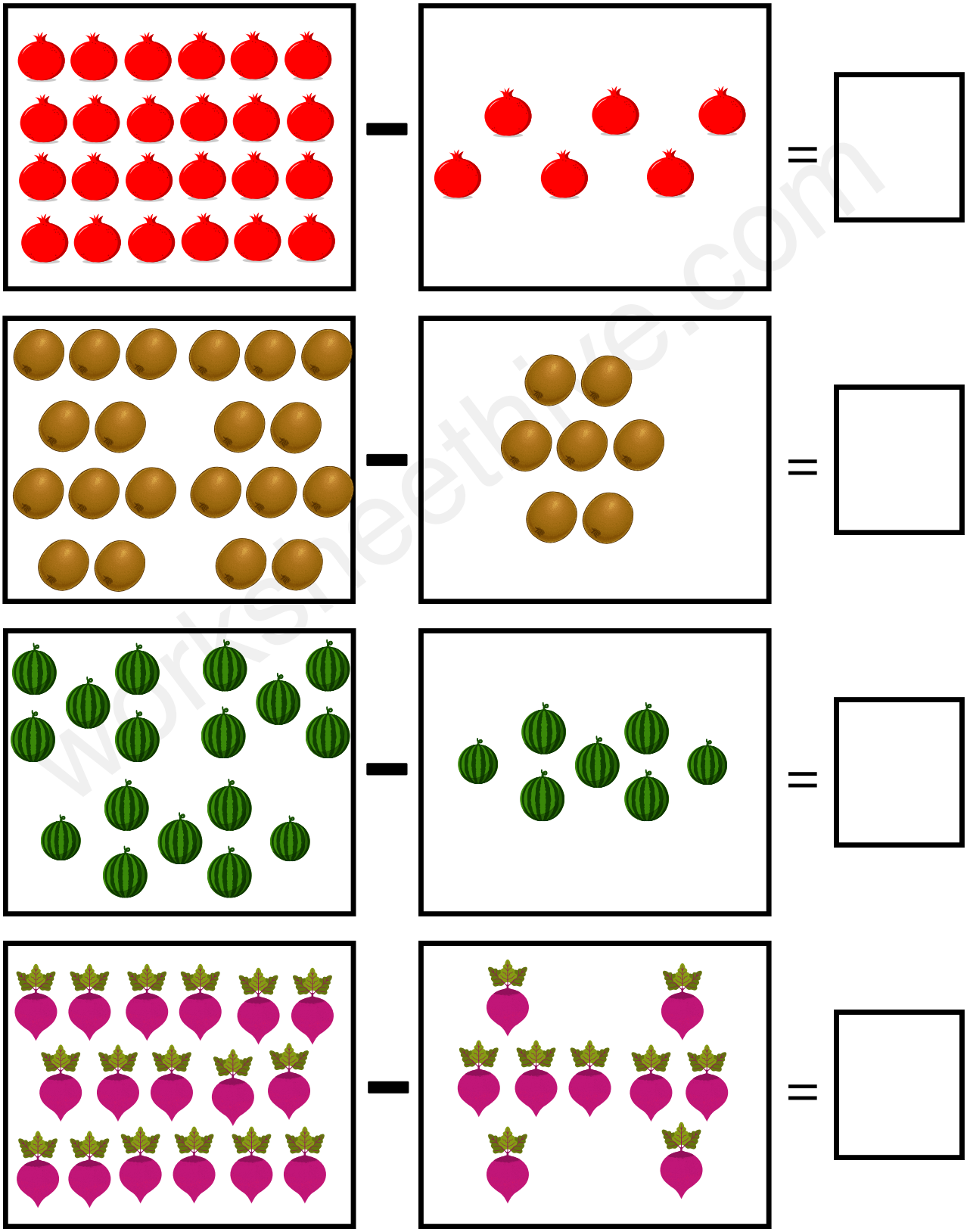

Count the pictures. Subtract and write the correct number in the box.

worksheethive.com